Name .....

Measurement and Data
2.MD.10

Lesson 4

Make Bar Graphs

My Homework

Homework Helper

eHelp

Need help? connectED.mcgraw-hill.com

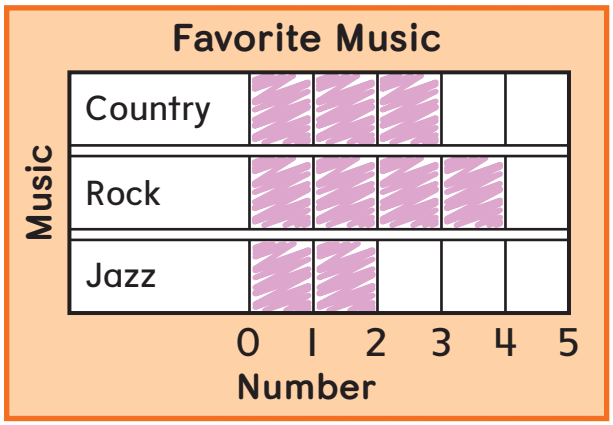

You can use data from a tally chart to make a bar graph.

Favorite Music	Tally	Total
Country	|||	3
Rock	||||	4
Jazz	||	2

Practice

Helpful Hint
Color 1 box for each tally mark.

Use the tally chart to make a bar graph.

1.

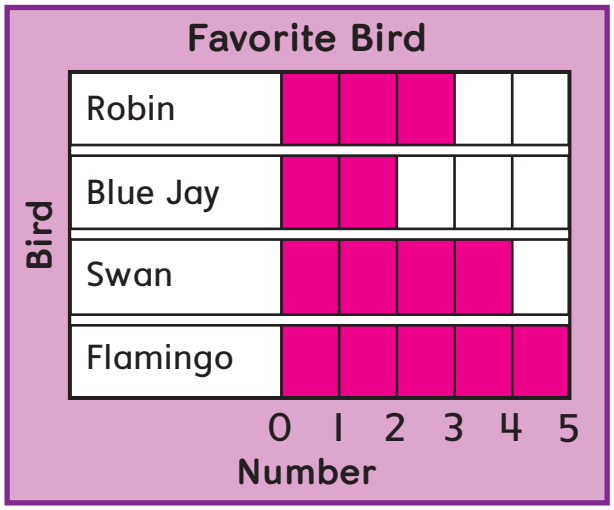

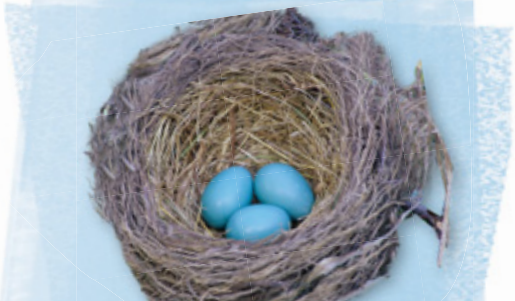

Favorite Bird	Tally	Total
Robin	|||	3
Blue Jay	||	2
Swan	||||	4
Flamingo	~~||||~~	5

Copyright © McGraw-Hill Education Jane Sapinsky/SuperStock/Alamy

Use the tally chart to make a bar graph.

2.

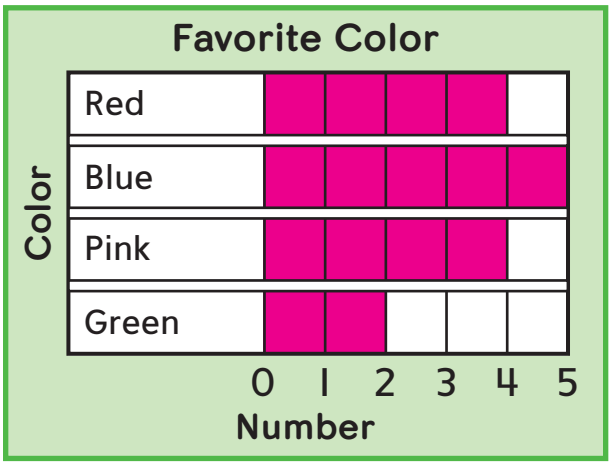

Favorite Color	Tally	Total
Red	IIII	4
Blue	~~IIII~~	5
Pink	IIII	4
Green	II	2

Brain Builders

Use the data to fill in the bar graph.

3.

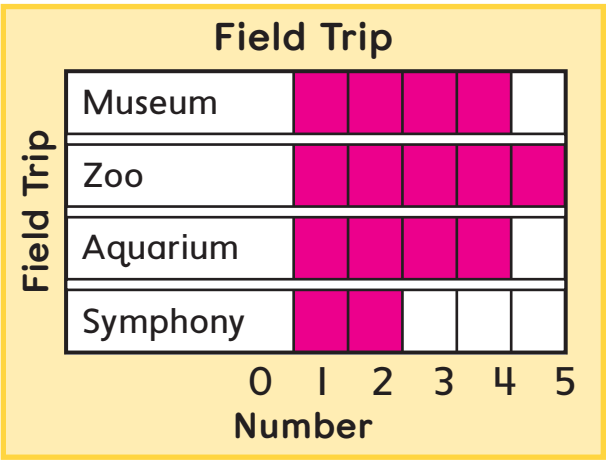

15 people voted on their favorite field trip. 2 voted for the symphony. 5 voted for the zoo. The same number voted for the museum and the aquarium.

Vocabulary Check

4. Circle the **bar graph.**

Favorite Milk	Tally	Total
Chocolate	~~IIII~~	5
White	II	2
Strawberry	III	3

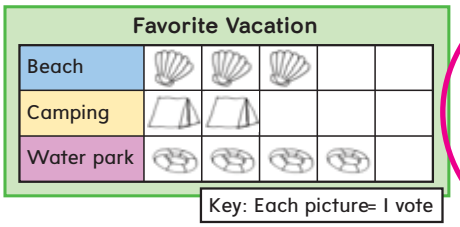

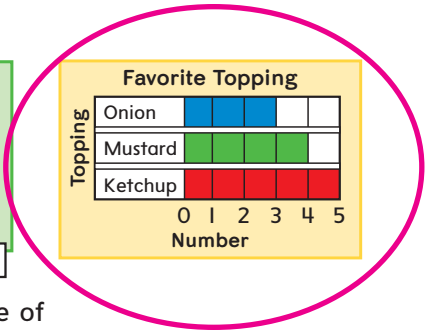

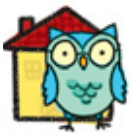

Math at Home Help your child make a bar graph of the type of weather he or she sees for a week.

Copyright © McGraw-Hill Education